SUPPORT LEARNING – RECOGNISING DECIMAL TENTHS

1.

Write the amount of coloured sand as a decimal and as a fraction.

a)

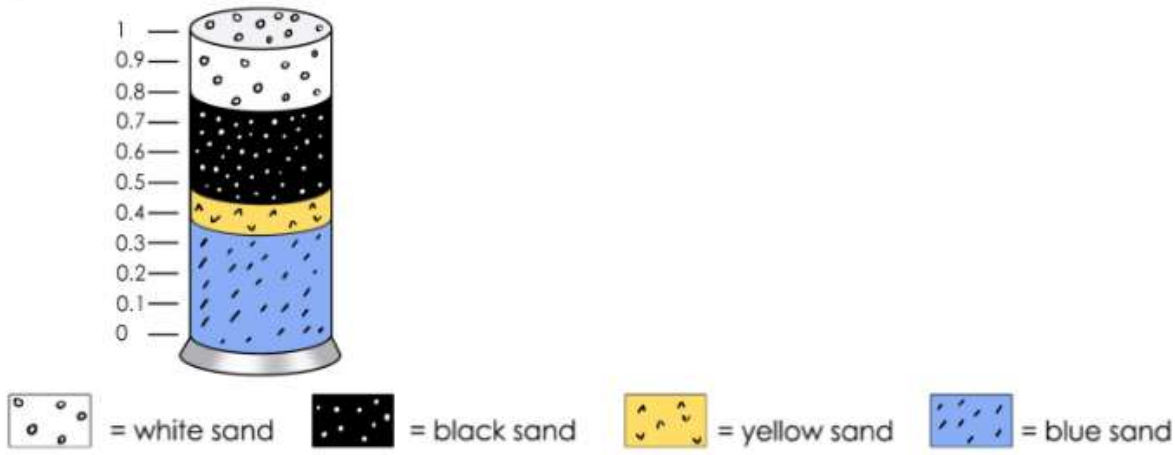

Write the amount of coloured sand as a decimal and as a fraction.

b)

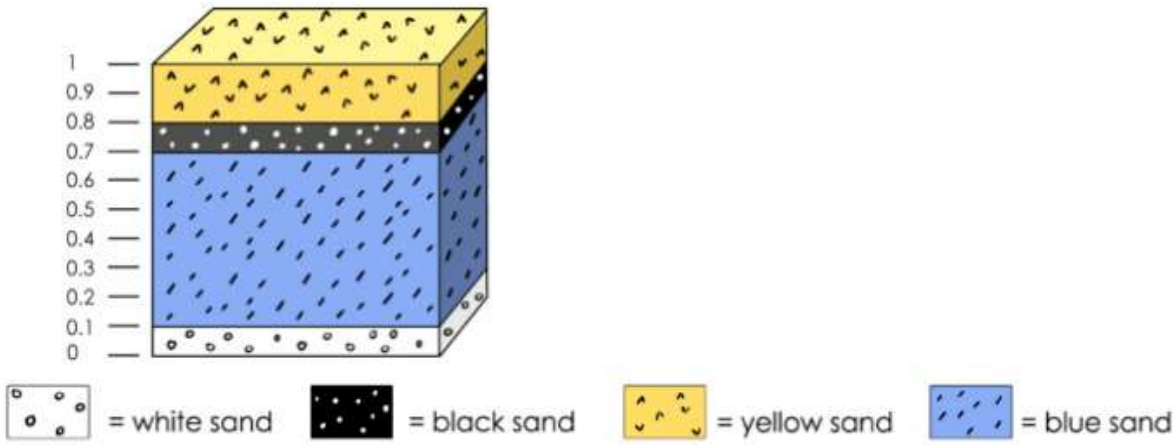

Write the amount of coloured sand as a decimal and as a fraction.

c)

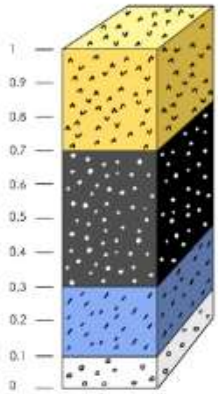

= white sand = black sand = yellow sand = blue sand

Write the amount of coloured sand as a decimal and as a fraction.

d)

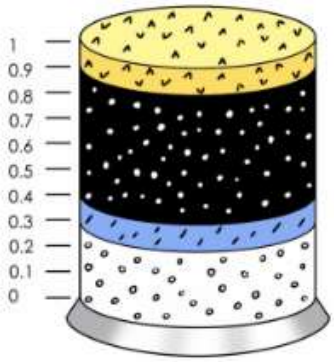

= white sand = black sand = yellow sand = blue sand